doodlelearning
By Discovery Education

Find the Sum Worksheet

Name: Date:

Number line

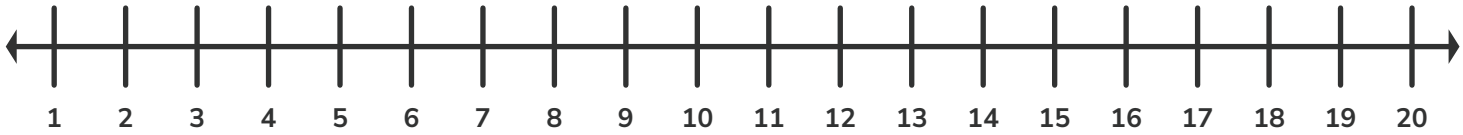

1. Using a number line, find the sum of 3 + 7

2. Using a number line, find the sum of 5 + 6

3.

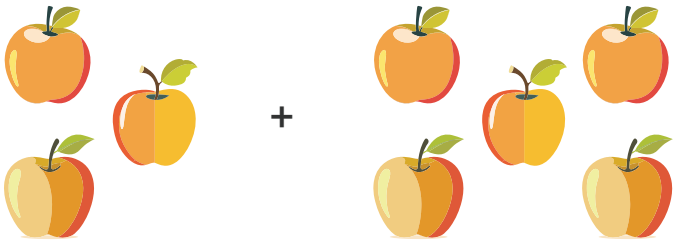

Lisa has 3 apples. She buys 5 more apples from the store. How many apples does Lisa have in total now?

4.

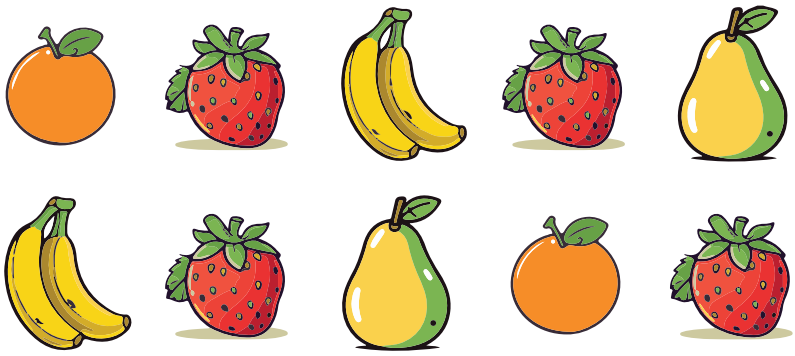

How many strawberries are there total?

5 Which of the following is incorrect?

a) 4 + 6 = 10 b) 7 + 8 = 15 c) 5 + 3 = 8 d) 6 + 7 = 14

6 Which of the following is incorrect?

a) 6 + 8 = 15 b) 3 + 6 = 9 c) 4 + 8 = 12 d) 2 + 9 = 11

7 Fill in the blank: ____ + 11 = 23

8 Fill in the blank: 14 + ____ = 30