doodlelearning
By Discovery Education

Subtraction with Regrouping Worksheet

Name: Date:

Test out a few problems to practice your subtraction skills!

1. Write the following equation as a vertical expression using the column method: 13 - 7 = 6

2. Write the following equation as a vertical expression using the column method: 19 - 4 = 5

3. Solve the following problem using subtraction with regrouping: 23 - 15

4. Solve the following problem using subtraction with regrouping: 18 - 14

5 Samantha has 45 cups in her cabinet. She wants to give away 17 of them to make space. Write this subtraction problem in the form of a vertical equation

6 Thomas buys 32 pencils from the supply store, and decides to give 14 of them to his sister Elizabeth. How many pencils does Thomas have left?

7 Ellen collects 22 fireflies outside. After keeping them in a jar for a while, she chooses to let 8 of them go. How many fireflies are left inside the jar?

8 Sarah has 28 marbles in her collection. She decides to give away 12 marbles to her friend. How many marbles does Sarah have left in her collection?