doodlelearning
By Discovery Education

Subtraction with Exchanging Worksheet

Name: Date:

Test out a few problems to practice your subtraction skills!

1. Write the following equation as a vertical expression using the column method: 135 – 47 =

2. Write the following equation as a vertical expression using the column method: 194 – 85 =

3. Solve the following problem using subtraction with exchanging:
273 – 158 =

4. Solve the following problem using subtraction with exchanging:
186 – 142 =

5 Samantha has 245 cups in her cabinet. She wants to give away 117 of them to make space. Write this subtraction problem in the form of a vertical equation.

6 Thomas buys 132 pencils from the supply store and decides to give 114 of them to his sister Elizabeth. How many pencils does Thomas have left?

7 Ellen collects 122 fireflies outside. After keeping them in a jar for a while, she chooses to let 98 of them go. How many fireflies are left inside the jar?

8 Sarah has 328 marbles in her collection. She decides to give away 112 marbles to her friend. How many marbles does Sarah have left in her collection?